South African Money Chart

Enlarge and laminate or duplicate and use to practice " shopping"

SA Money		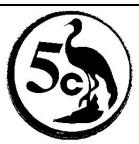 5 cents= 5c
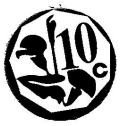 10 cents= 10c	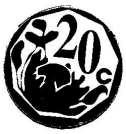 20 cents= 20c	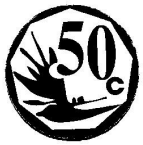 50 cents= 50c
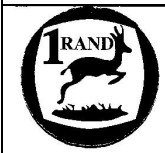 1 Rand = R1.00	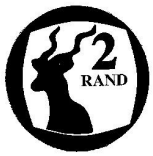 2 Rand= R2.00	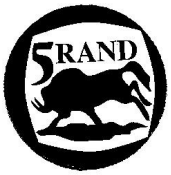 5 Rand= R5.00
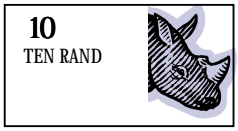 Ten Rand= R10	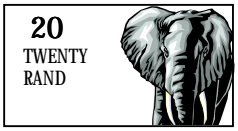 20 Rand= R20	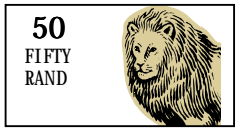 50 Rand= R50
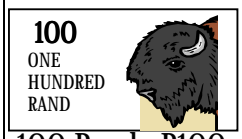 100 Rand= R100		

Add all the coins in each row

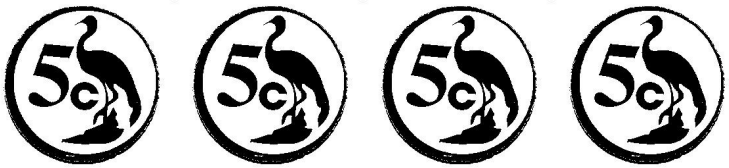	cents
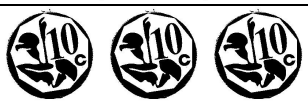	cents
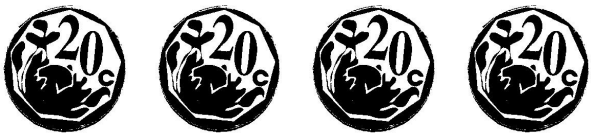	cents
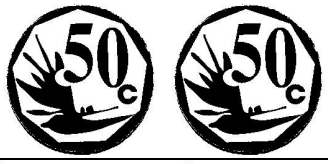	cents
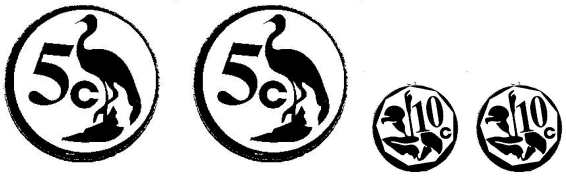	cents
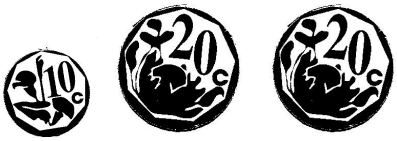	cents
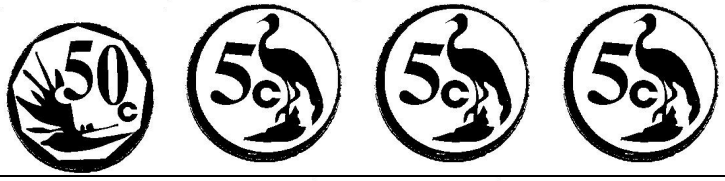	cents
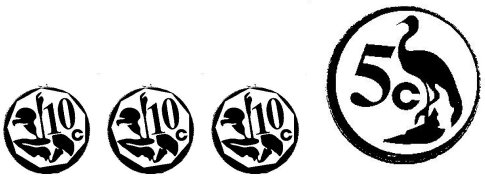	cents
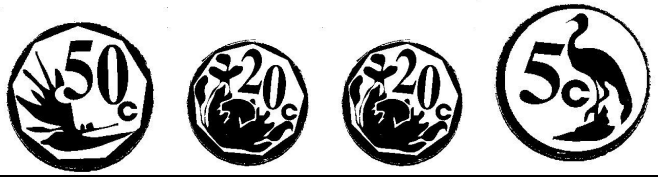	cents

Match the money to the correct amount

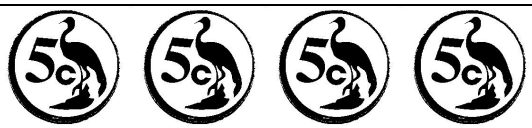	15 cents
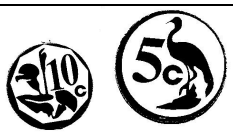	20 cents
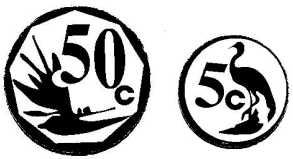	25 cents
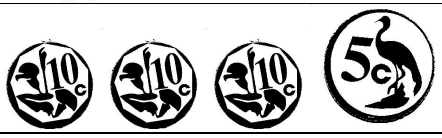	55 cents
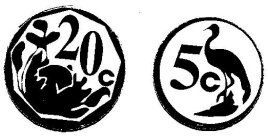	35 cents
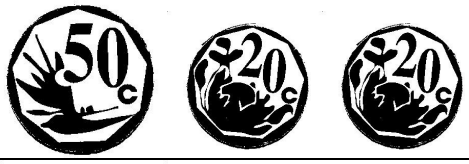	70 cents
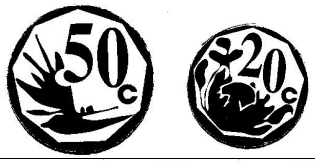	40 cents
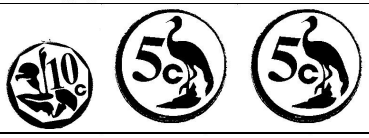	90 cents
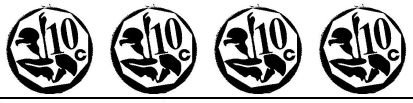	20 cents
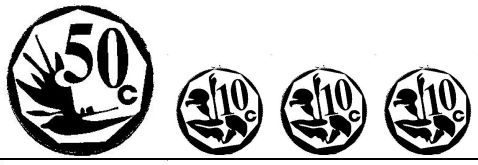	60 cents
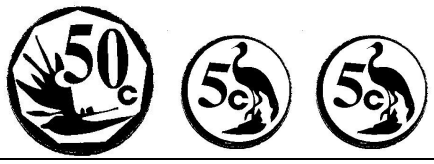	80 cents

Practice with rand coins:

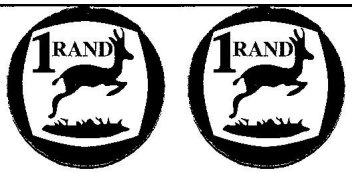	_____ Rands R_____
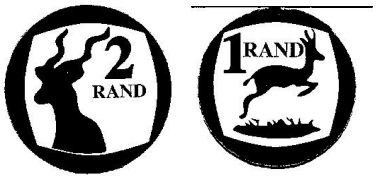	_____ Rands R_____
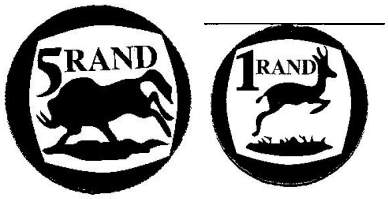	_____ Rands R_____
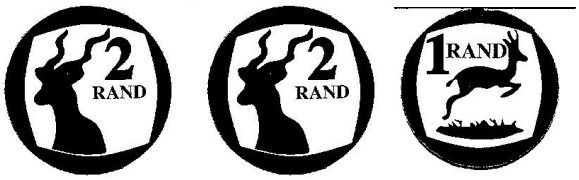	_____ Rands R_____
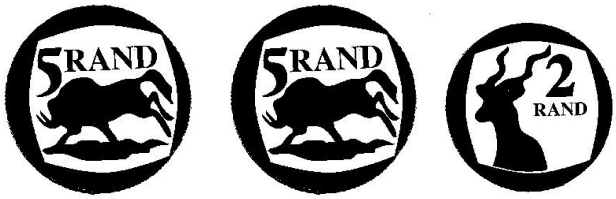	_____ Rands R_____
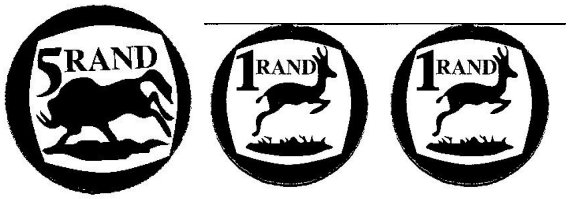	_____ Rands R_____
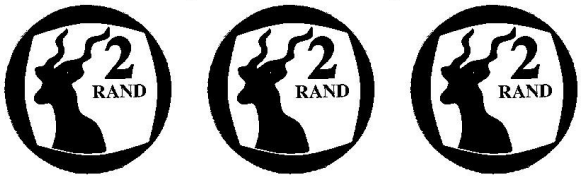	_____ Rands R_____

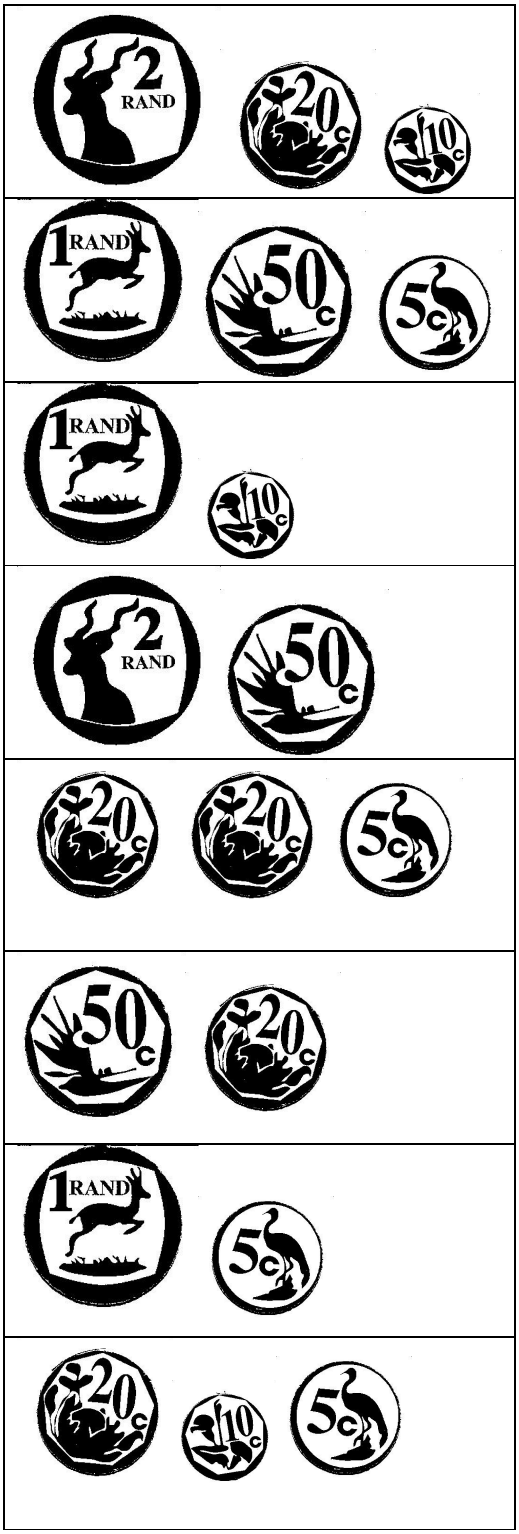

Find the correct coins to make the following rands and cents to buy what is on the sales ticket:

○	R1,10 ball of wool
○	R1, 05 book
○	R2,30 toy car
○	45c a toffee
○	35c beads
○	R1,55 2 pens
○	R2,50 bucket
○	R1,10 chocolate

Circle or colour in the correct coins

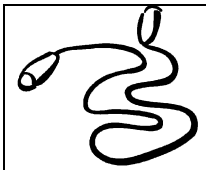 R2,50	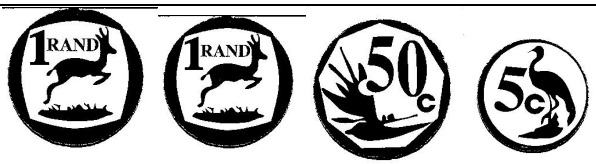
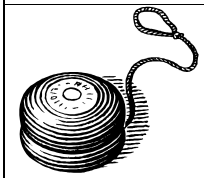 75c	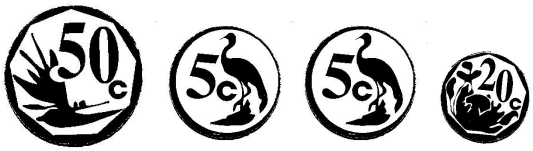
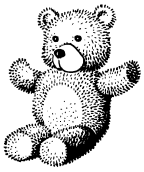 R5,50	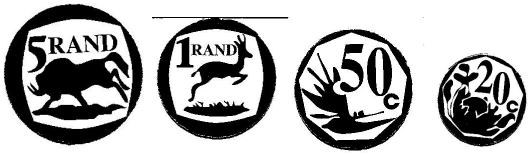
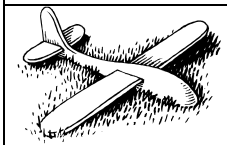 R7,00	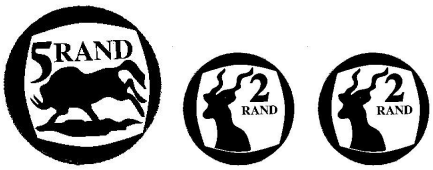
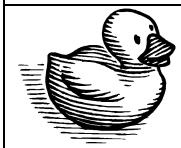 25c	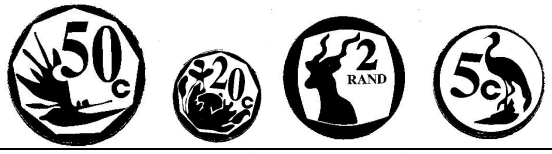
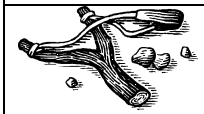 R1,55	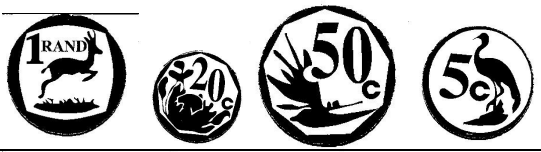
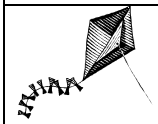 R4,60	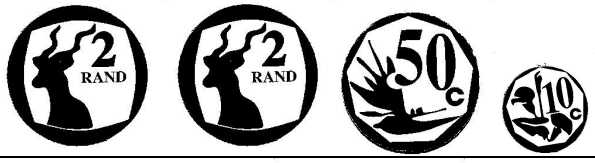
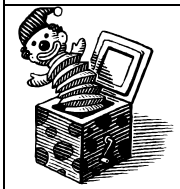 R6,80	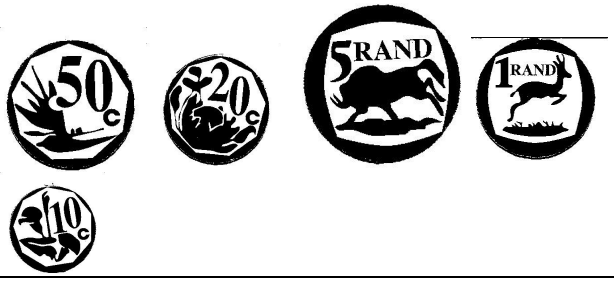

More or Less money. Write the amount in each box. Cut out and group the shapes from each row - most or less

R_,___

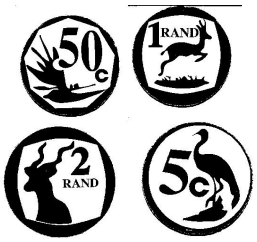

R_,___

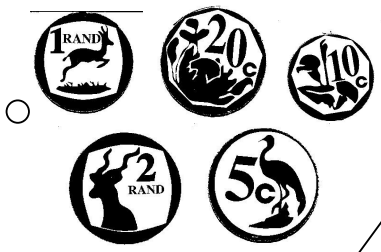

R_,___

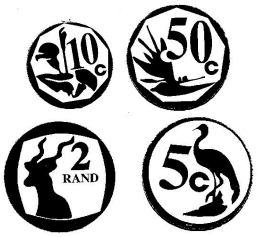

R_,___

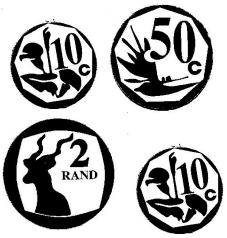

R_,___

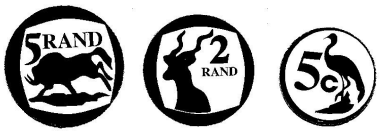

R_,___

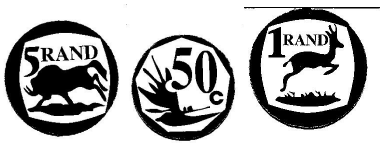

R_,___

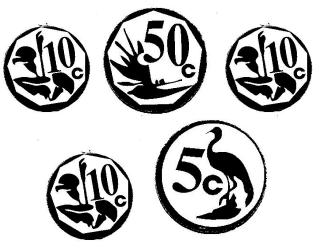

R_,___

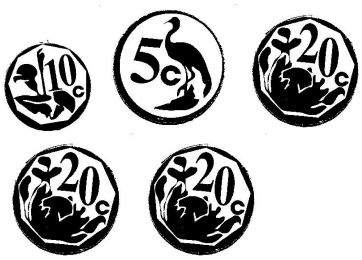

Write Yes or No
Is the amount of money is enough to buy the item?

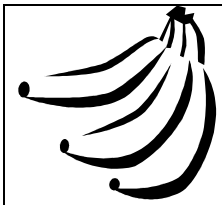 75c 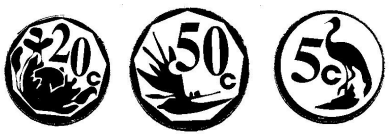	
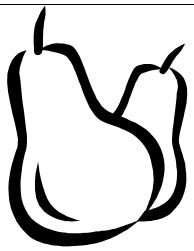 45c 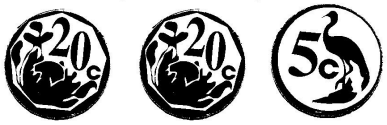	
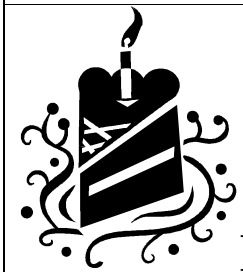 R2,50 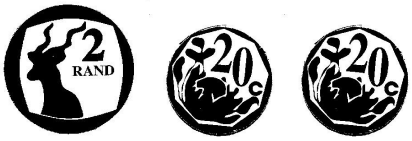	
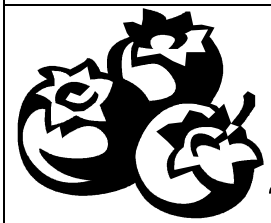 75c 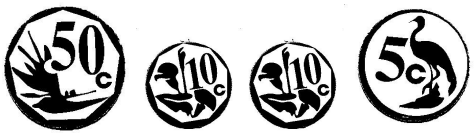	
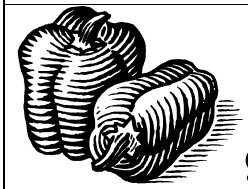 90c 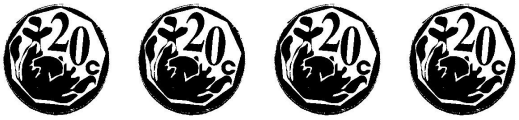	
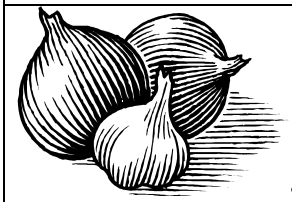 35c 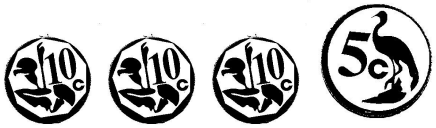	
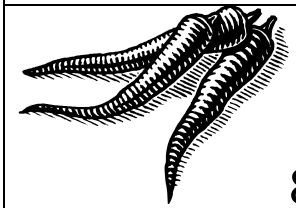 85c 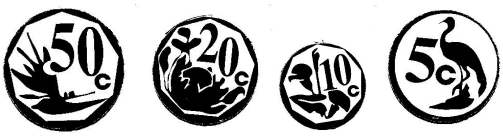	

How much money is there in each set?

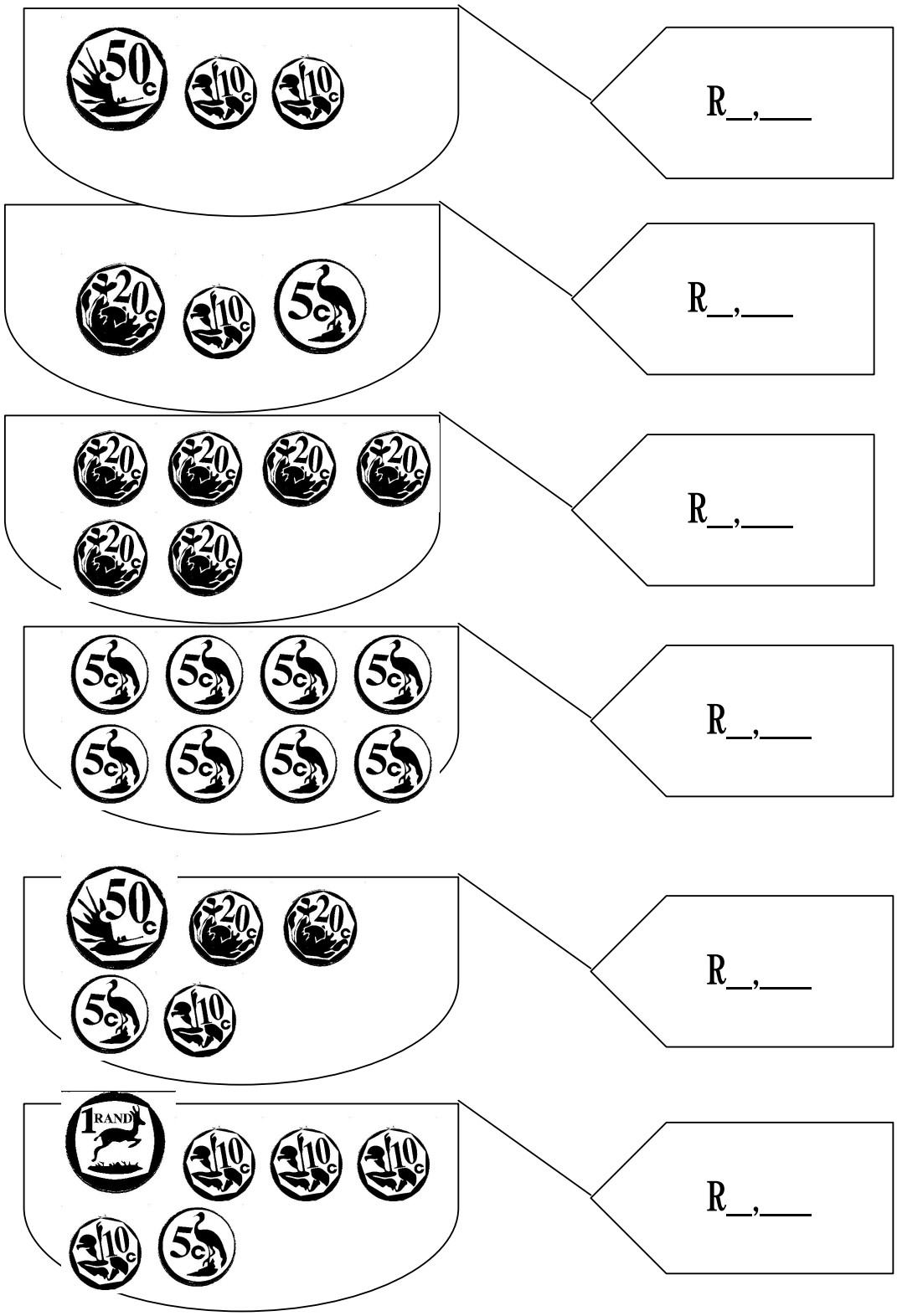

Changing money – join to the right coin

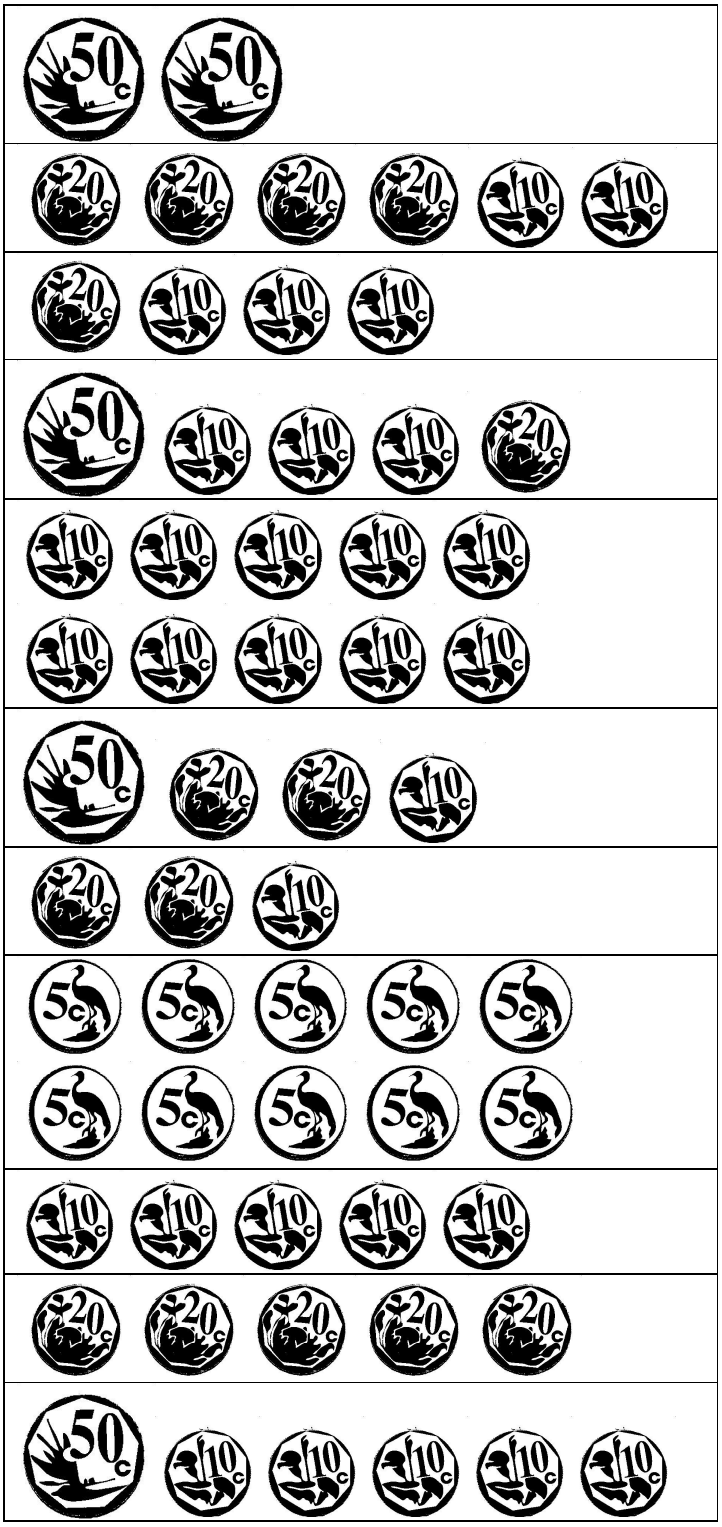

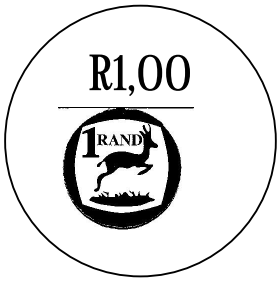

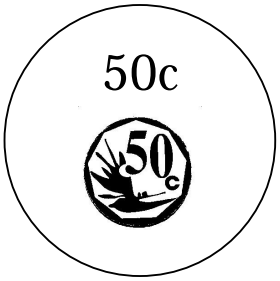

Which is cheaper?

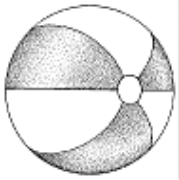 R4,00	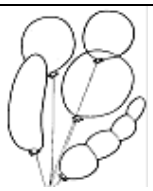 R0,55
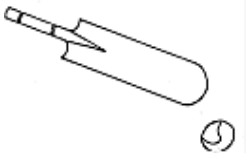 R5,50	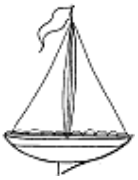 R5,05
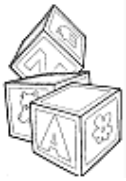 R0,75	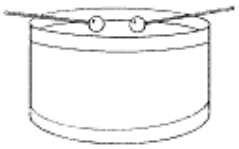 R0.90
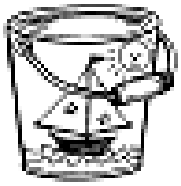 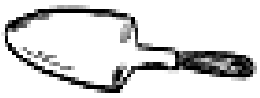 R2,00	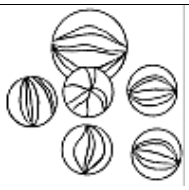 R0,25
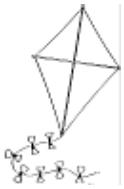 R3,30	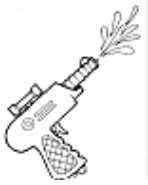 R3,80
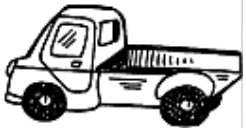 R12	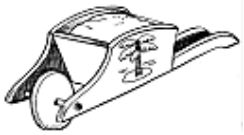 R11,95
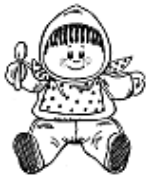 R1,90	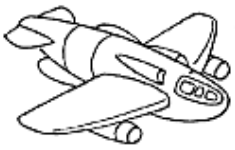 R1,95

Shopping

How much money do you need to buy these 2 things?

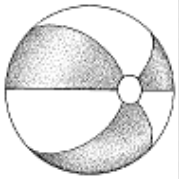 R4,00	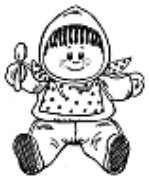 R1,90	R_,___
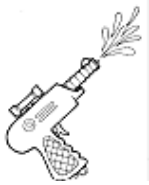 R3,80	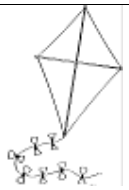 R3,00	R_,___
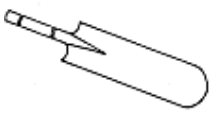 R5,50	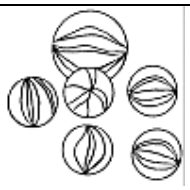 50c	R_,___
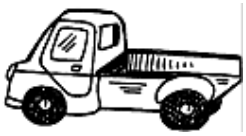 R10	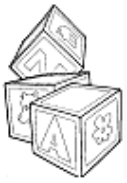 75c	R_,___

How much change do you get from R5 if you buy this?

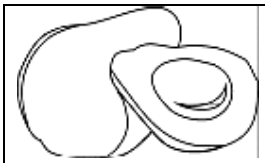 R2,50	
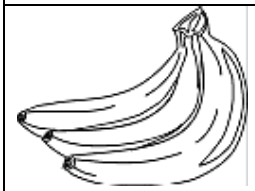 R3,00	
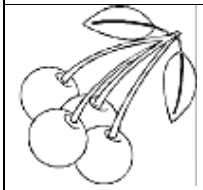 R4,20	
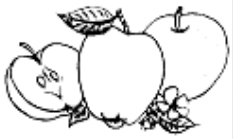 R1,30	

Work out the money you have, will spend and the change you will receive

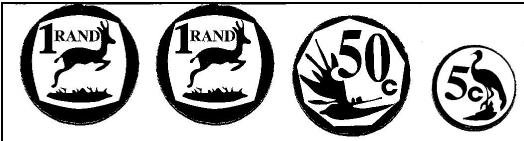 R_.___	You spend R1,50	Your change is R_,___
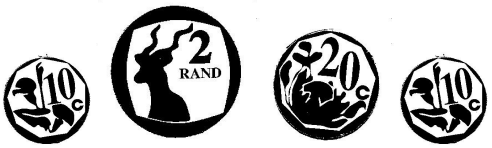 R_.___	You spend R2,00	Your change is R_,___
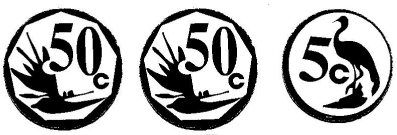 R_.___	You spend 50c	Your change is R_,___
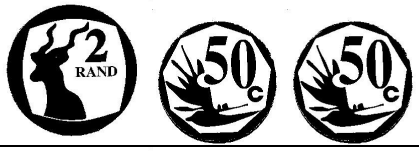	You spend R2,00	Your change is R_,___
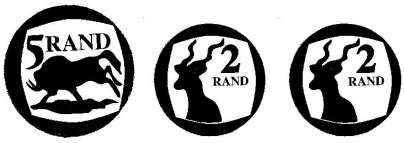	You spend R5,00	Your change is R_,___
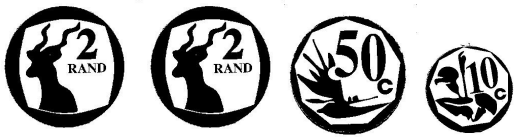	You spend R2,10	Your change is R_,___
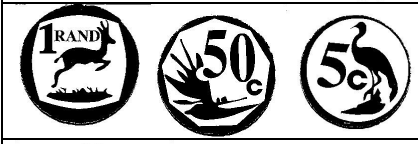	You spend 55c	Your change is R_,___
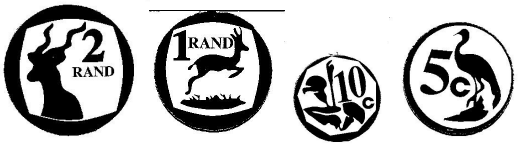	You spend R2,10	Your change is R_,___
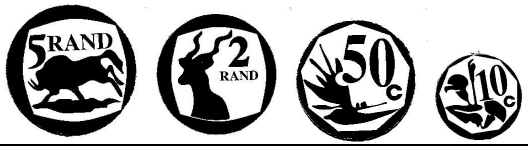	You spend R6,00	Your change is R_,___