# South African Money Chart

Enlarge and laminate or duplicate and use to practice " shopping"

| | | |
|---|---|---|
| SA Money | | 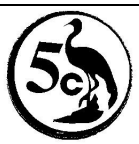  5 cents= 5c |
| 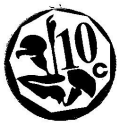  10 cents= 10c | 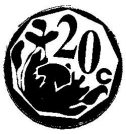  20 cents= 20c | 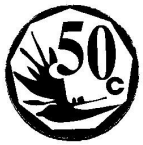  50 cents= 50c |
| 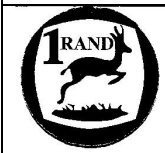  1 Rand = R1.00 | 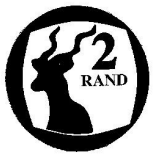  2 Rand= R2.00 | 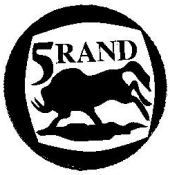  5 Rand= R5.00 |
| 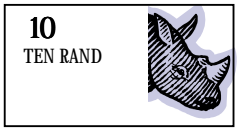  Ten Rand= R10 | 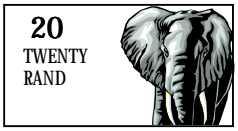  20 Rand= R20 | 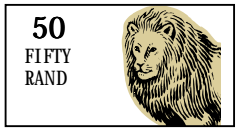  50 Rand= R50 |
| 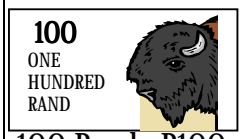  100 Rand= R100 | | |

## Add all the coins in each row

| | |
|---|---|
| 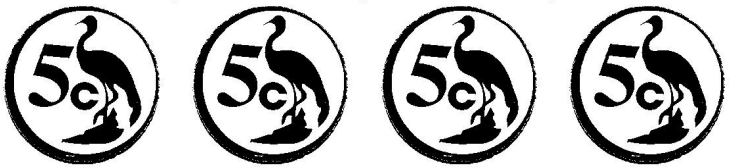 | cents |
| 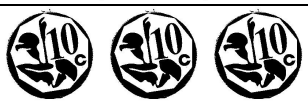 | cents |
| 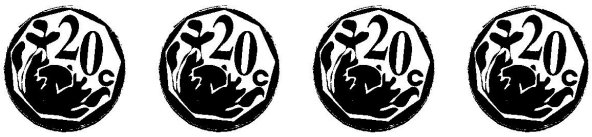 | cents |
| 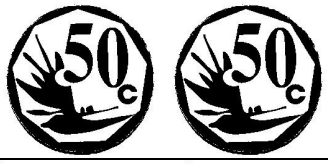 | cents |
| 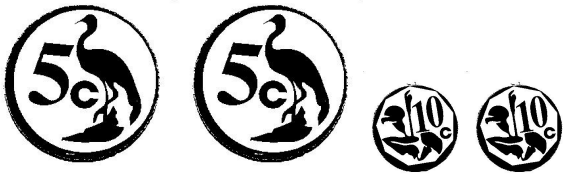 | cents |
| 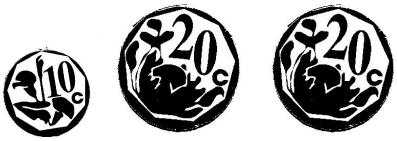 | cents |
| 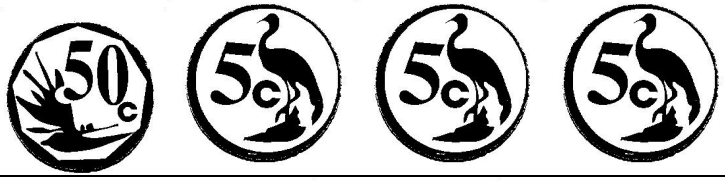 | cents |
| 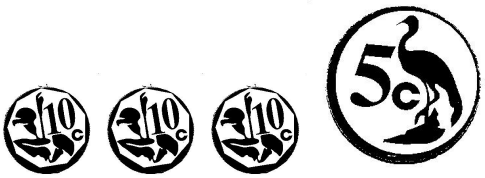 | cents |
| 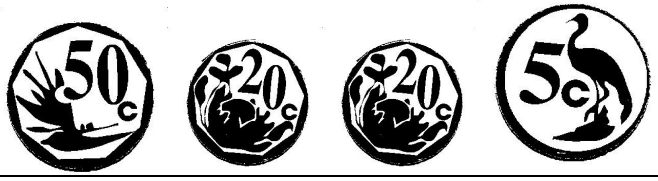 | cents |

# Match the money to the correct amount

| | |
|---|---|
| 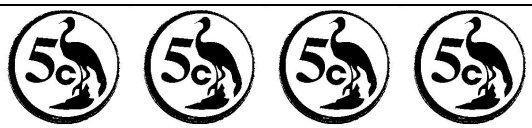 | 15 cents |
| 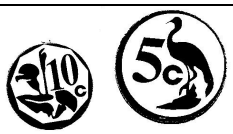 | 20 cents |
| 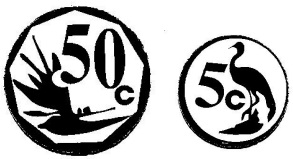 | 25 cents |
| 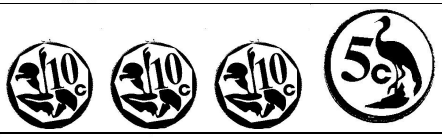 | 55 cents |
| 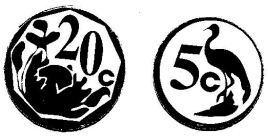 | 35 cents |
| 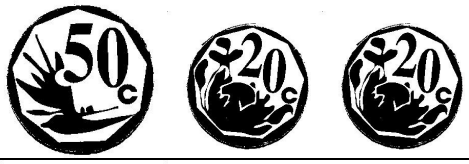 | 70 cents |
| 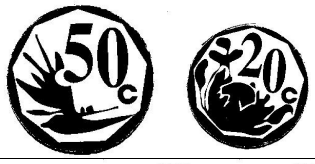 | 40 cents |
| 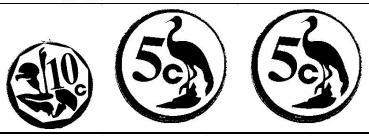 | 90 cents |
| 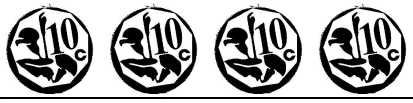 | 20 cents |
| 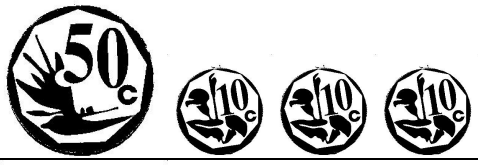 | 60 cents |
| 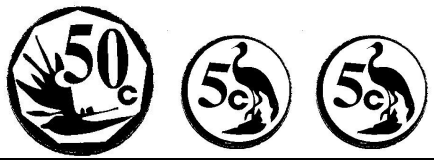 | 80 cents |

## Practice with rand coins:

| | |
|---|---|
| 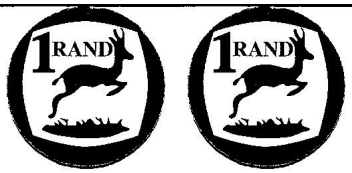  | _____ Rands<br>R_____ |
| 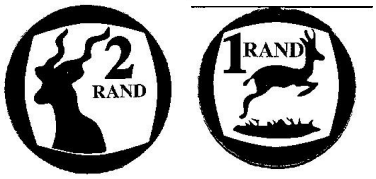  | _____ Rands<br>R_____ |
| 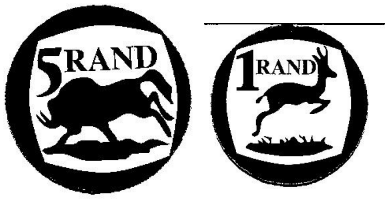  | _____ Rands<br>R_____ |
| 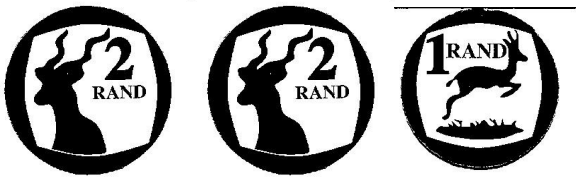  | _____ Rands<br>R_____ |
| 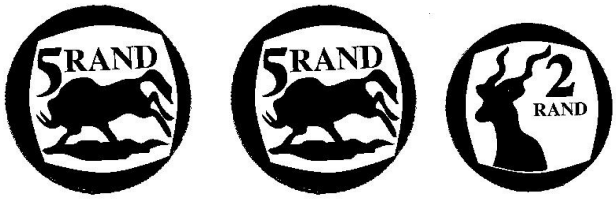  | _____ Rands<br>R_____ |
| 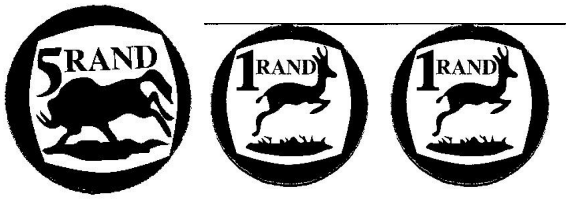  | _____ Rands<br>R_____ |
| 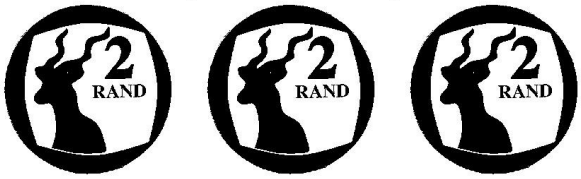  | _____ Rands<br>R_____ |

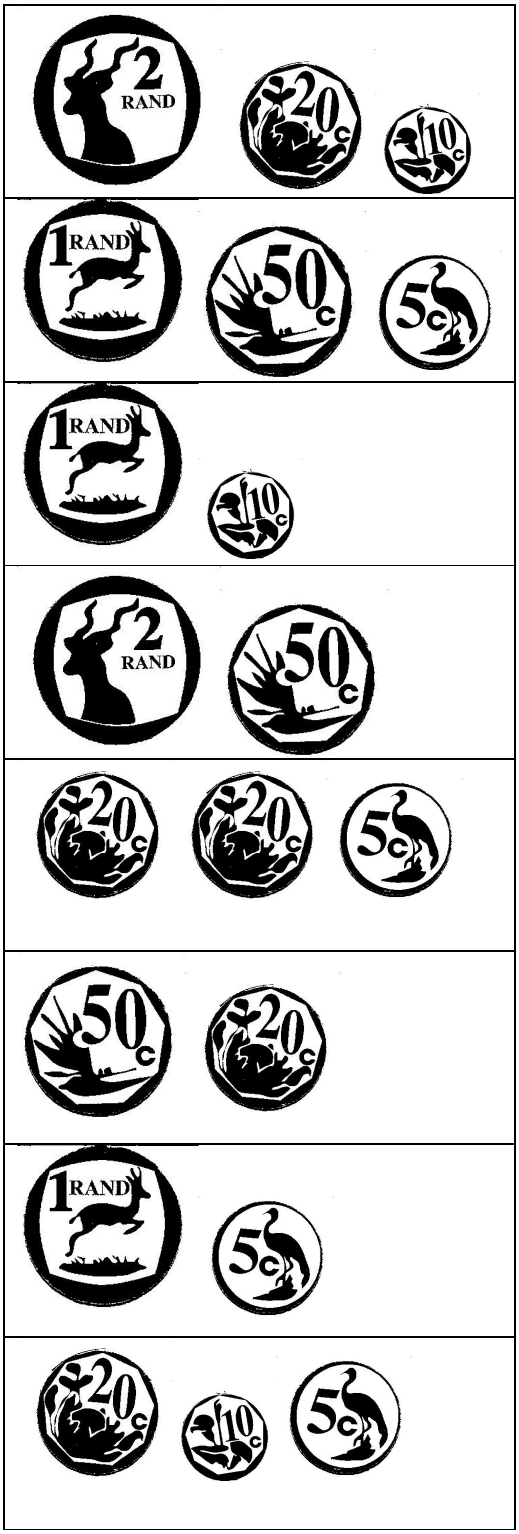

**Find the correct coins to make the following rands and cents to buy what is on the sales ticket:**

| | |
|---|---|
| ○ | R1,10<br>ball of wool |
| ○ | R1, 05<br>book |
| ○ | R2,30<br>toy car |
| ○ | 45c<br>a toffee |
| ○ | 35c<br>beads |
| ○ | R1,55<br>2 pens |
| ○ | R2,50<br>bucket |
| ○ | R1,10<br>chocolate |

## Circle or colour in the correct coins

| | |
|---|---|
| 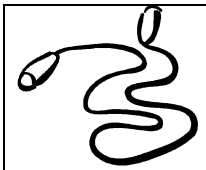 R2,50 | 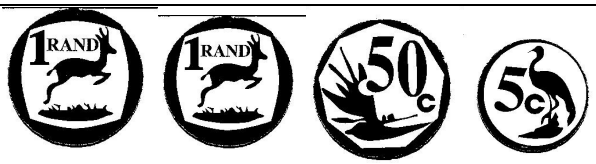 |
| 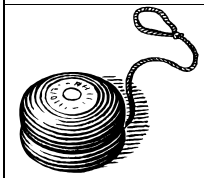 75c | 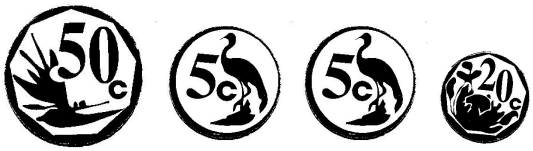 |
| 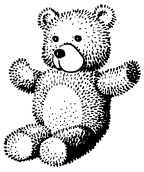 R5,50 | 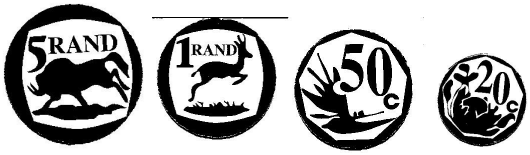 |
| 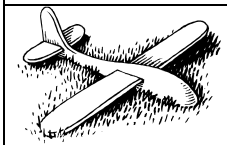 R7,00 | 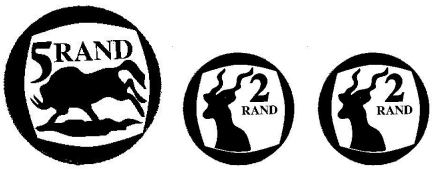 |
| 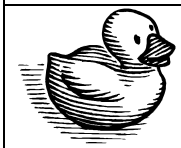 25c | 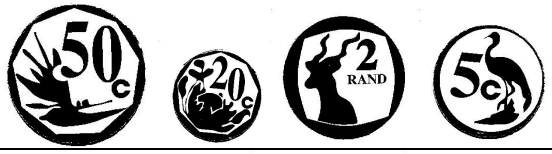 |
| 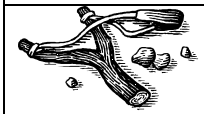 R1,55 | 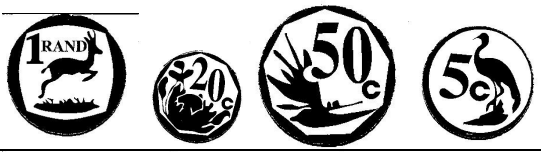 |
| 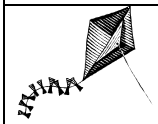 R4,60 | 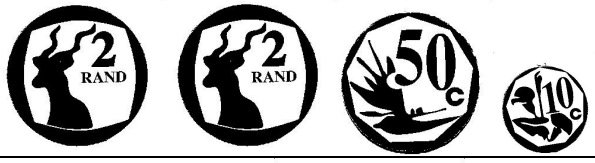 |
| 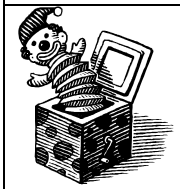 R6,80 | 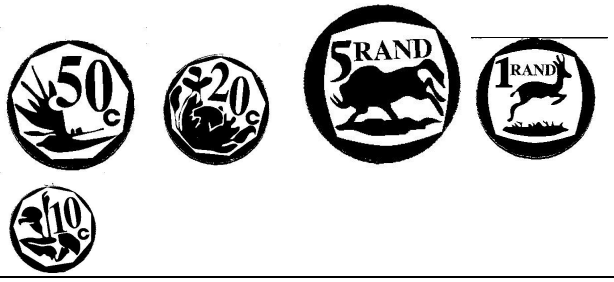 |

**More or Less money. Write the amount in each box. Cut out and group the shapes from each row - most or less**

R_,___

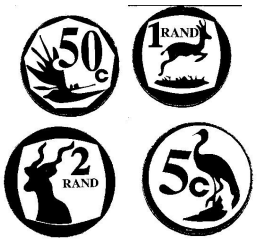


R_,___

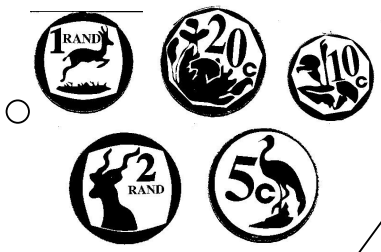


R_,___

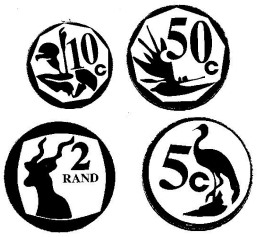


R_,___

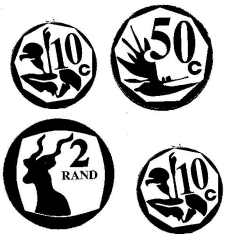


R_,___

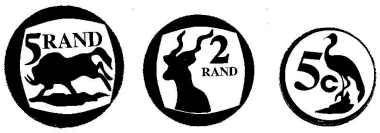


R_,___

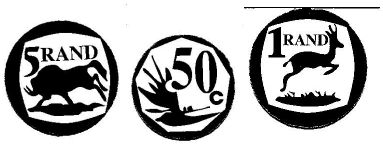


R_,___

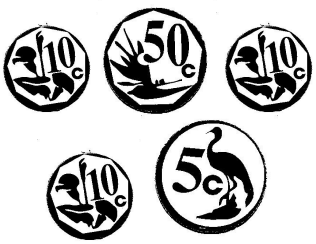


R_,___

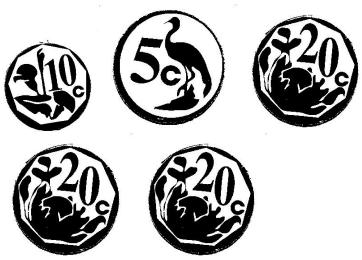

**Write Yes or No**
**Is the amount of money is enough to buy the item?**

| | |
|---|---|
| 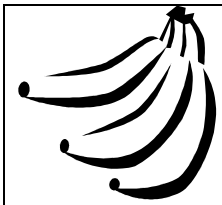 75c 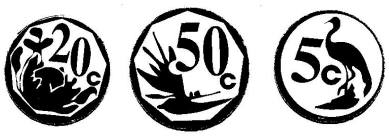 | |
| 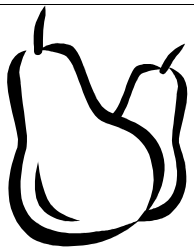 45c 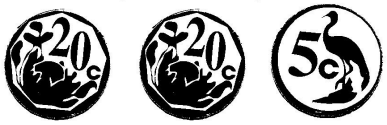 | |
| 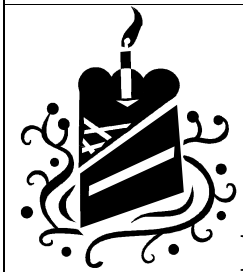 R2,50 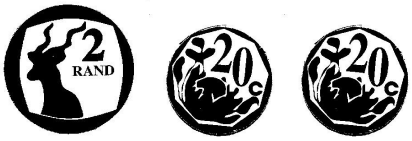 | |
| 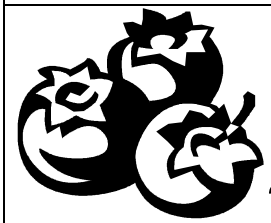 75c 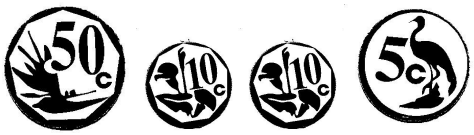 | |
| 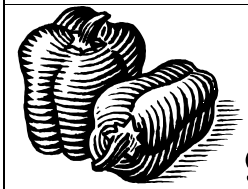 90c 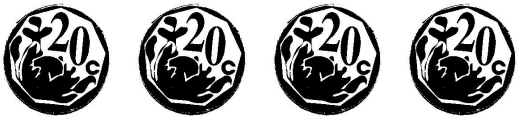 | |
| 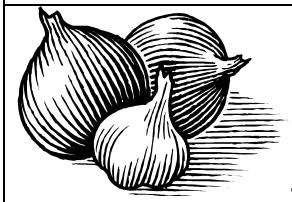 35c 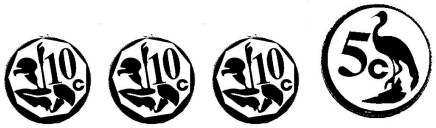 | |
| 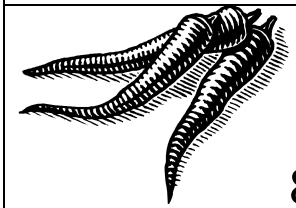 85c 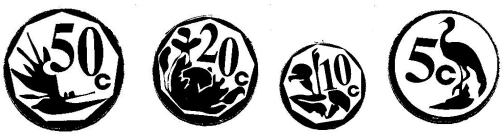 | |

# How much money is there in each set?

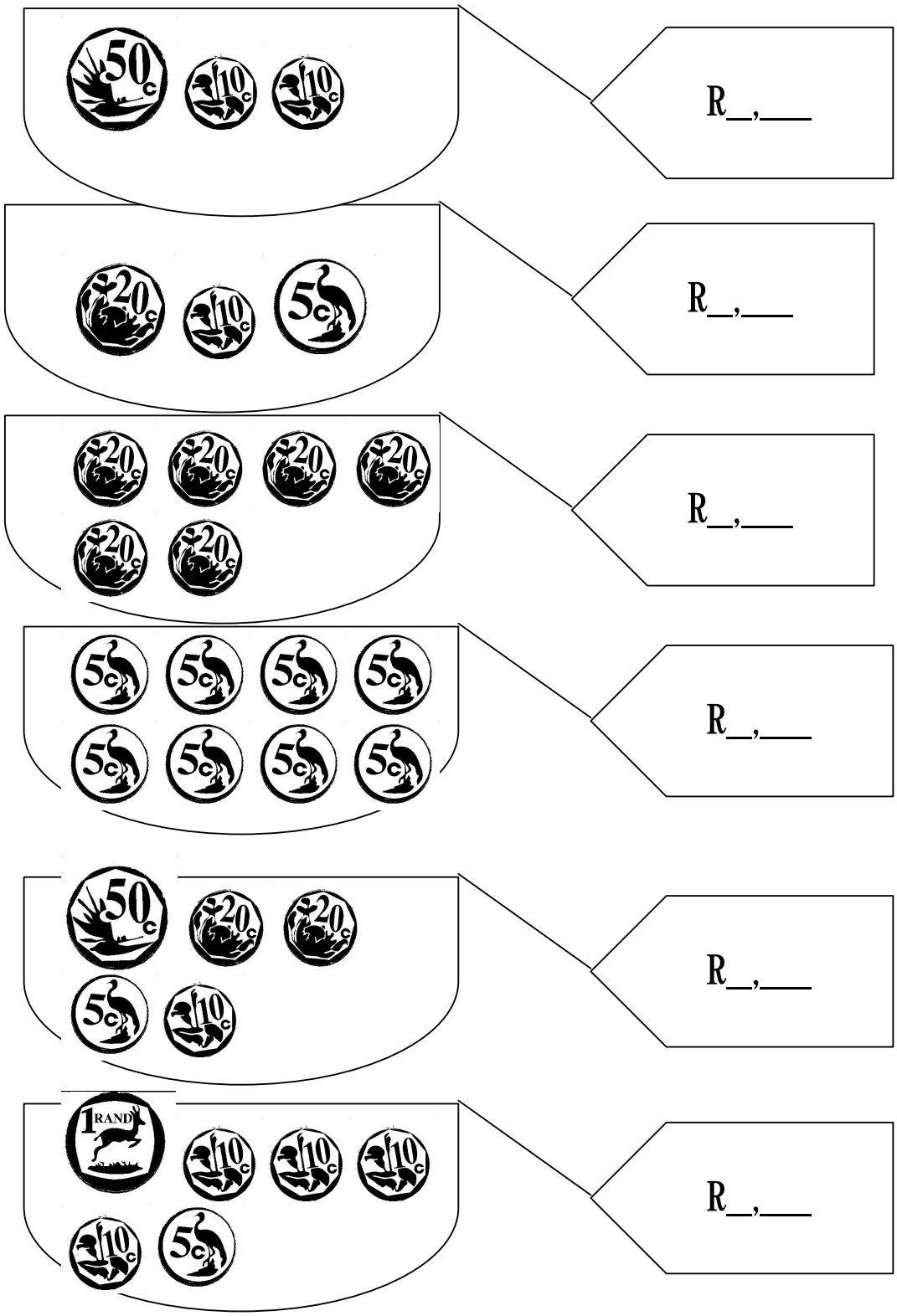

# Changing money – join to the right coin

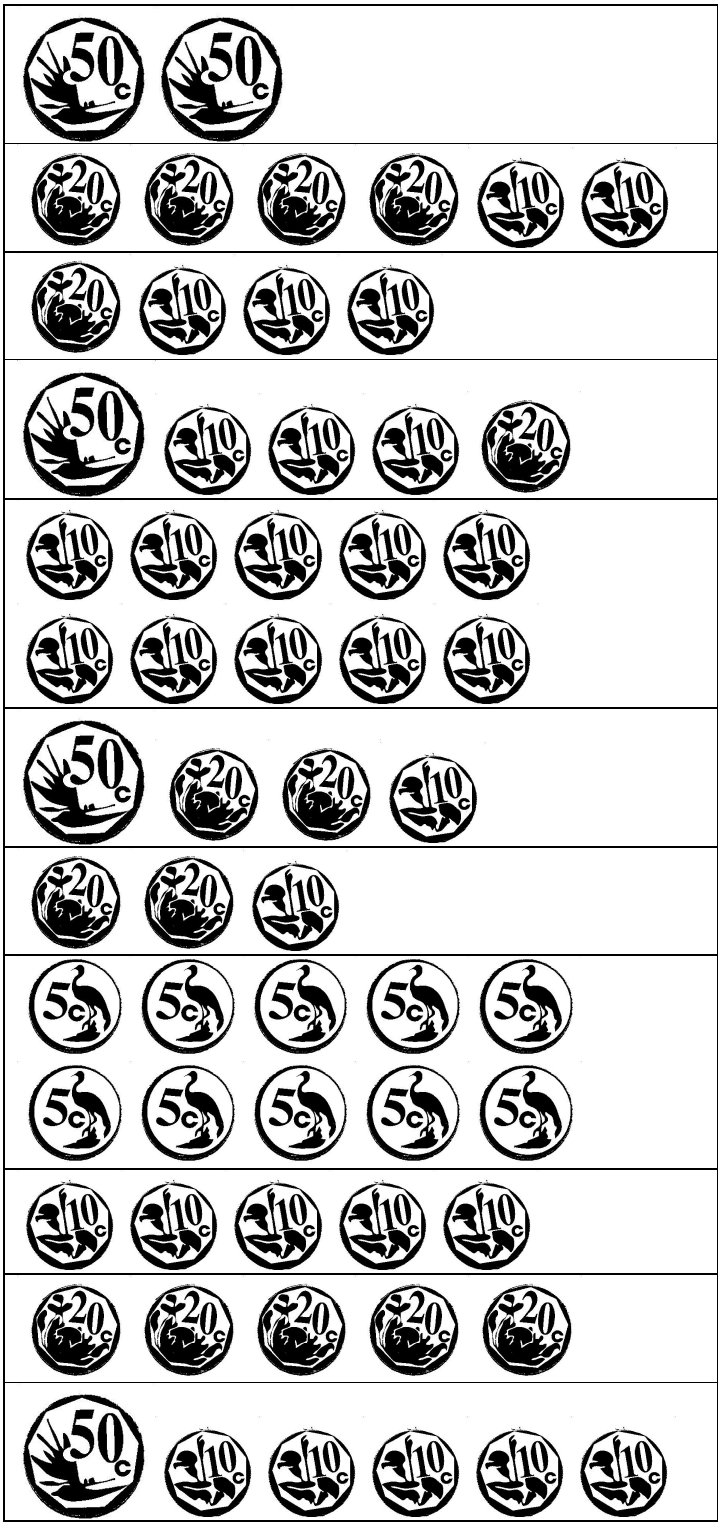

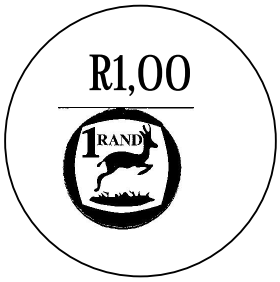


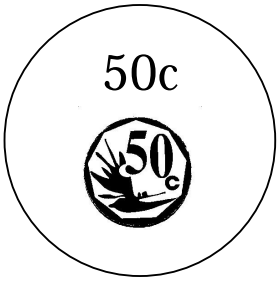

# Which is cheaper?

| | |
|---|---|
| 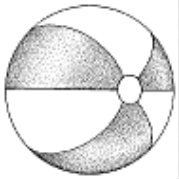 R4,00 | 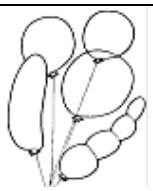 R0,55 |
| 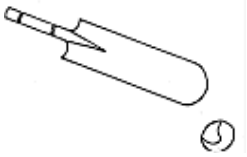 R5,50 | 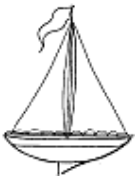 R5,05 |
| 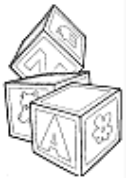 R0,75 | 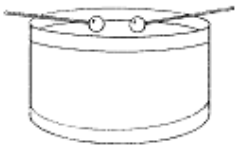 R0.90 |
| 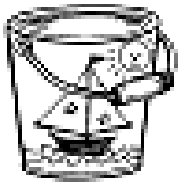 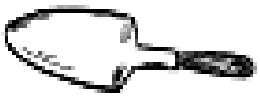 R2,00 | 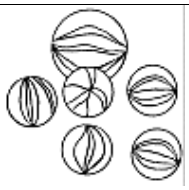 R0,25 |
| 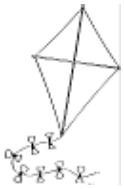 R3,30 | 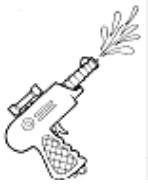 R3,80 |
| 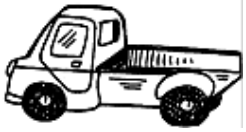 R12 | 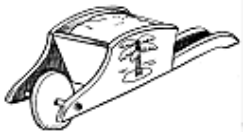 R11,95 |
| 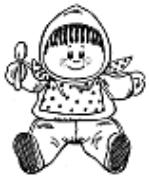 R1,90 | 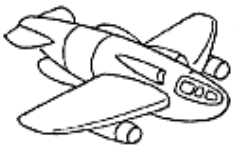 R1,95 |

## Shopping

## How much money do you need to buy these 2 things?

| | | |
|---|---|---|
| 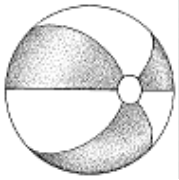 R4,00 | 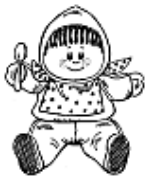 R1,90 | R_,___ |
| 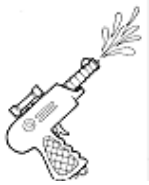 R3,80 | 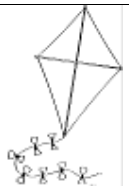 R3,00 | R_,___ |
| 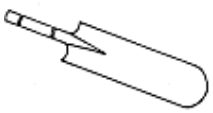 R5,50 | 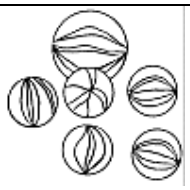 50c | R_,___ |
| 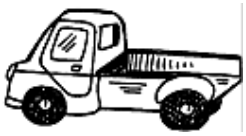 R10 | 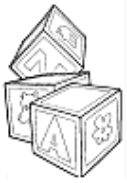 75c | R_,___ |

## How much change do you get from R5 if you buy this?

| | |
|---|---|
| 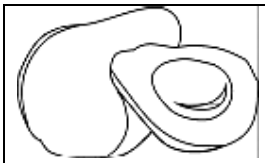 R2,50 | |
| 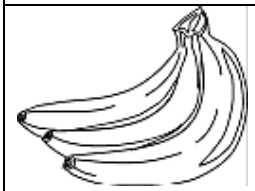 R3,00 | |
| 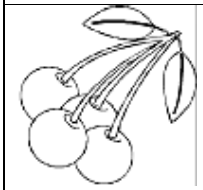 R4,20 | |
| 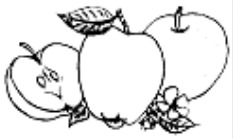 R1,30 | |

## Work out the money you have, will spend and the change you will receive

| | | |
|---|---|---|
| 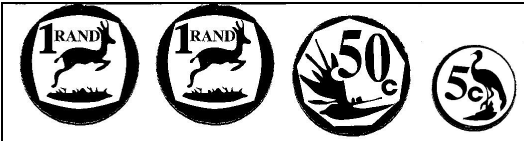 R_.___ | You spend R1,50 | Your change is R_,___ |
| 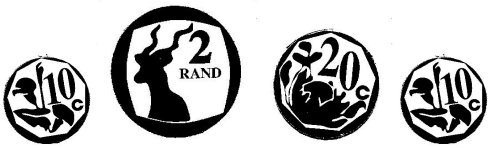 R_.___ | You spend R2,00 | Your change is R_,___ |
| 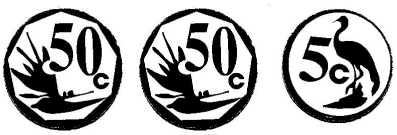 R_.___ | You spend 50c | Your change is R_,___ |
| 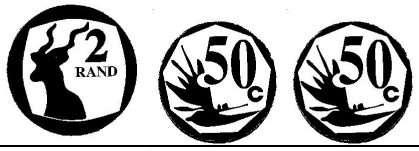 | You spend R2,00 | Your change is R_,___ |
| 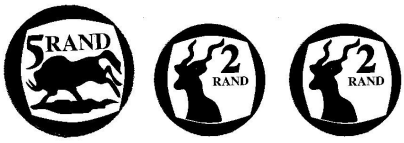 | You spend R5,00 | Your change is R_,___ |
| 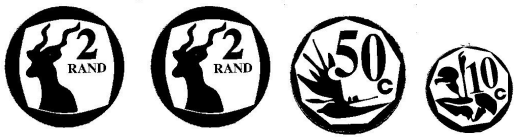 | You spend R2,10 | Your change is R_,___ |
| 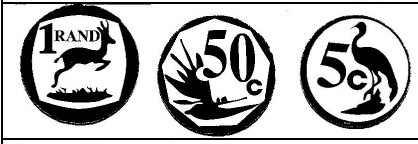 | You spend 55c | Your change is R_,___ |
| 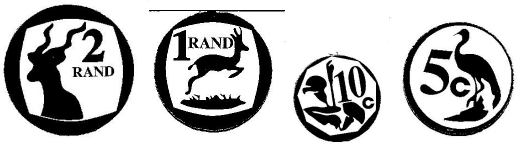 | You spend R2,10 | Your change is R_,___ |
| 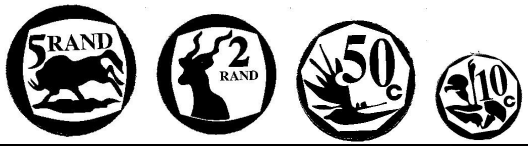 | You spend R6,00 | Your change is R_,___ |